Solve each problem.

Answers

1. _____
2. _____
3. _____
4. _____
5. _____

1)

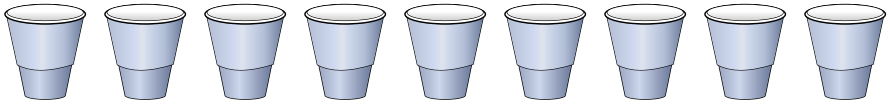

At a party, cups were filled with different amounts of soda.

$\frac{2}{8}$ $\frac{6}{8}$ $\frac{5}{8}$ $\frac{1}{8}$ $\frac{1}{8}$ $\frac{6}{8}$ $\frac{7}{8}$ $\frac{2}{8}$ $\frac{3}{8}$

If the soda had been poured into the cups evenly, how much would be in each cup?

2)

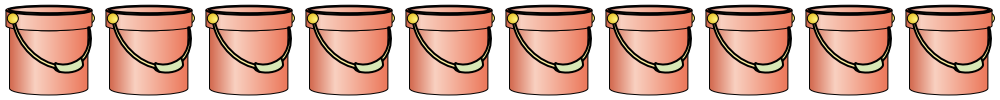

The buckets below are filled partially with sand.

$\frac{3}{5}$ $\frac{4}{5}$ $\frac{1}{5}$ $\frac{2}{5}$ $\frac{3}{5}$ $\frac{3}{5}$ $\frac{1}{5}$ $\frac{1}{5}$ $\frac{3}{5}$ $\frac{1}{5}$

If you wanted to make it so each bucket had the same amount, how much would each bucket be filled?

3)

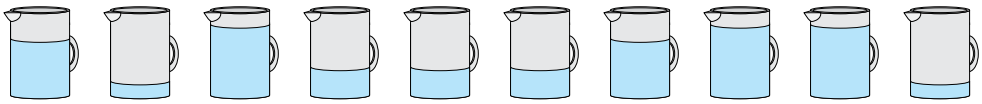

The pitchers below have different amounts of water in them.

$\frac{4}{6}$ $\frac{1}{6}$ $\frac{5}{6}$ $\frac{2}{6}$ $\frac{2}{6}$ $\frac{2}{6}$ $\frac{4}{6}$ $\frac{5}{6}$ $\frac{5}{6}$ $\frac{1}{6}$

If you were to redistribute the water so that each pitcher had the same amount, how much would be in each?

4)

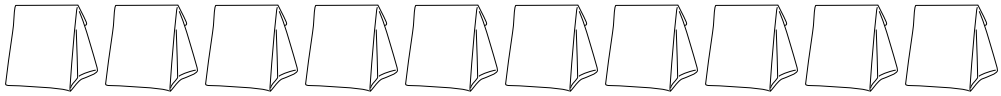

The bags of candy below are fractions of a pound.

$\frac{7}{8}$ $\frac{5}{8}$ $\frac{7}{8}$ $\frac{2}{8}$ $\frac{7}{8}$ $\frac{4}{8}$ $\frac{2}{8}$ $\frac{1}{8}$ $\frac{6}{8}$ $\frac{3}{8}$

If you were to redistribute the candy so that each bag had the same amount, how much would be in each?

5)

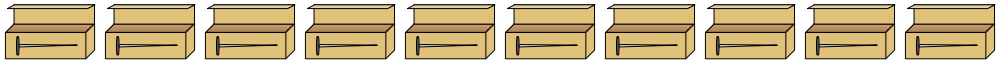

A builder had several boxes of nails that were partially full.

$\frac{1}{7}$ $\frac{5}{7}$ $\frac{5}{7}$ $\frac{3}{7}$ $\frac{6}{7}$ $\frac{3}{7}$ $\frac{1}{7}$ $\frac{4}{7}$ $\frac{4}{7}$ $\frac{1}{7}$

If he reorganized the nails so each box had the same quantity, how full would each box be?

1-5	80	60	40	20	0

Solve each problem.

1)

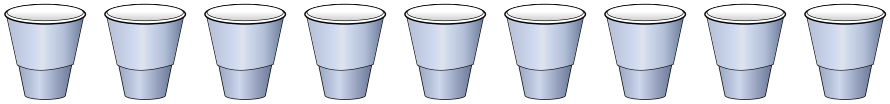

At a party, cups were filled with different amounts of soda.

$\frac{2}{8}$ $\frac{6}{8}$ $\frac{5}{8}$ $\frac{1}{8}$ $\frac{1}{8}$ $\frac{6}{8}$ $\frac{7}{8}$ $\frac{2}{8}$ $\frac{3}{8}$

If the soda had been poured into the cups evenly, how much would be in each cup?

2)

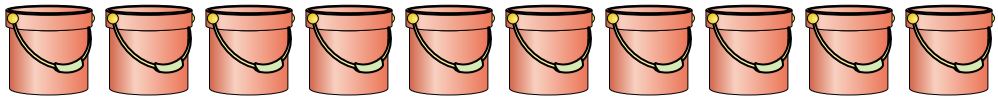

The buckets below are filled partially with sand.

$\frac{3}{5}$ $\frac{4}{5}$ $\frac{1}{5}$ $\frac{2}{5}$ $\frac{3}{5}$ $\frac{3}{5}$ $\frac{1}{5}$ $\frac{1}{5}$ $\frac{3}{5}$ $\frac{1}{5}$

If you wanted to make it so each bucket had the same amount, how much would each bucket be filled?

3)

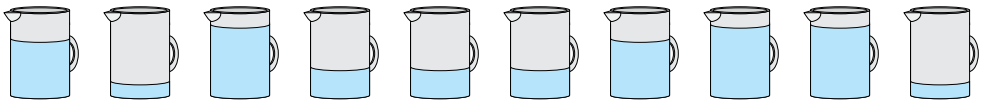

The pitchers below have different amounts of water in them.

$\frac{4}{6}$ $\frac{1}{6}$ $\frac{5}{6}$ $\frac{2}{6}$ $\frac{2}{6}$ $\frac{2}{6}$ $\frac{4}{6}$ $\frac{5}{6}$ $\frac{5}{6}$ $\frac{1}{6}$

If you were to redistribute the water so that each pitcher had the same amount, how much would be in each?

4)

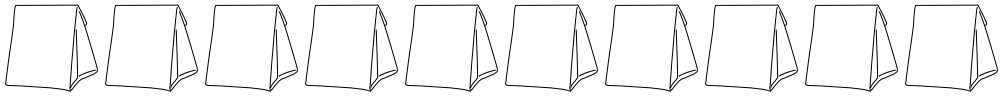

The bags of candy below are fractions of a pound.

$\frac{7}{8}$ $\frac{5}{8}$ $\frac{7}{8}$ $\frac{2}{8}$ $\frac{7}{8}$ $\frac{4}{8}$ $\frac{2}{8}$ $\frac{1}{8}$ $\frac{6}{8}$ $\frac{3}{8}$

If you were to redistribute the candy so that each bag had the same amount, how much would be in each?

5)

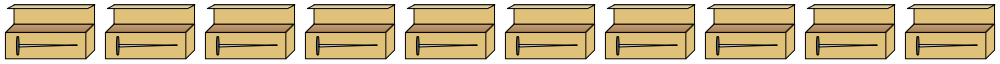

A builder had several boxes of nails that were partially full.

$\frac{1}{7}$ $\frac{5}{7}$ $\frac{5}{7}$ $\frac{3}{7}$ $\frac{6}{7}$ $\frac{3}{7}$ $\frac{1}{7}$ $\frac{4}{7}$ $\frac{4}{7}$ $\frac{1}{7}$

If he reorganized the nails so each box had the same quantity, how full would each box be?

Answers

1. $^{33}/_{72} = {}^{11}/_{24}$
2. $^{22}/_{50} = {}^{11}/_{25}$
3. $^{31}/_{60}$
4. $^{44}/_{80} = {}^{11}/_{20}$
5. $^{33}/_{70}$

1-5	80	60	40	20	0